Diploma Programme
Programme du diplôme
Programa del Diploma

Geography
Higher level and standard level
Paper 2 – resources booklet

Wednesday 8 November 2017 (morning)

Instructions to candidates

- Do not open this resources booklet until instructed to do so.
- Use the resources as appropriate to the questions in paper 2.

7 pages

8817 – 5204
© International Baccalaureate Organization 2017

International Baccalaureate®
Baccalauréat International
Bachillerato Internacional

https://xtremepape.rs/

Blank page

https://xtremepape.rs/

Option B — Oceans and their coastal margins

3.

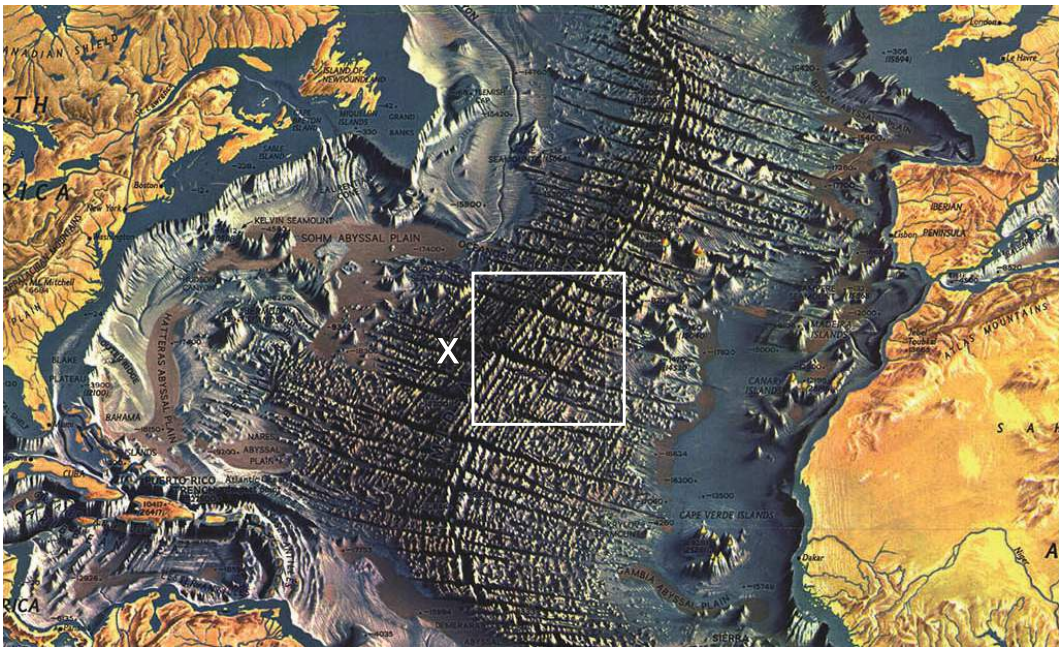

The map shows part of the North Atlantic sea floor.

[Source: Heinrich Berann/National Geographic Creative]

https://xtremepape.rs/

Option C — Extreme environments

5.

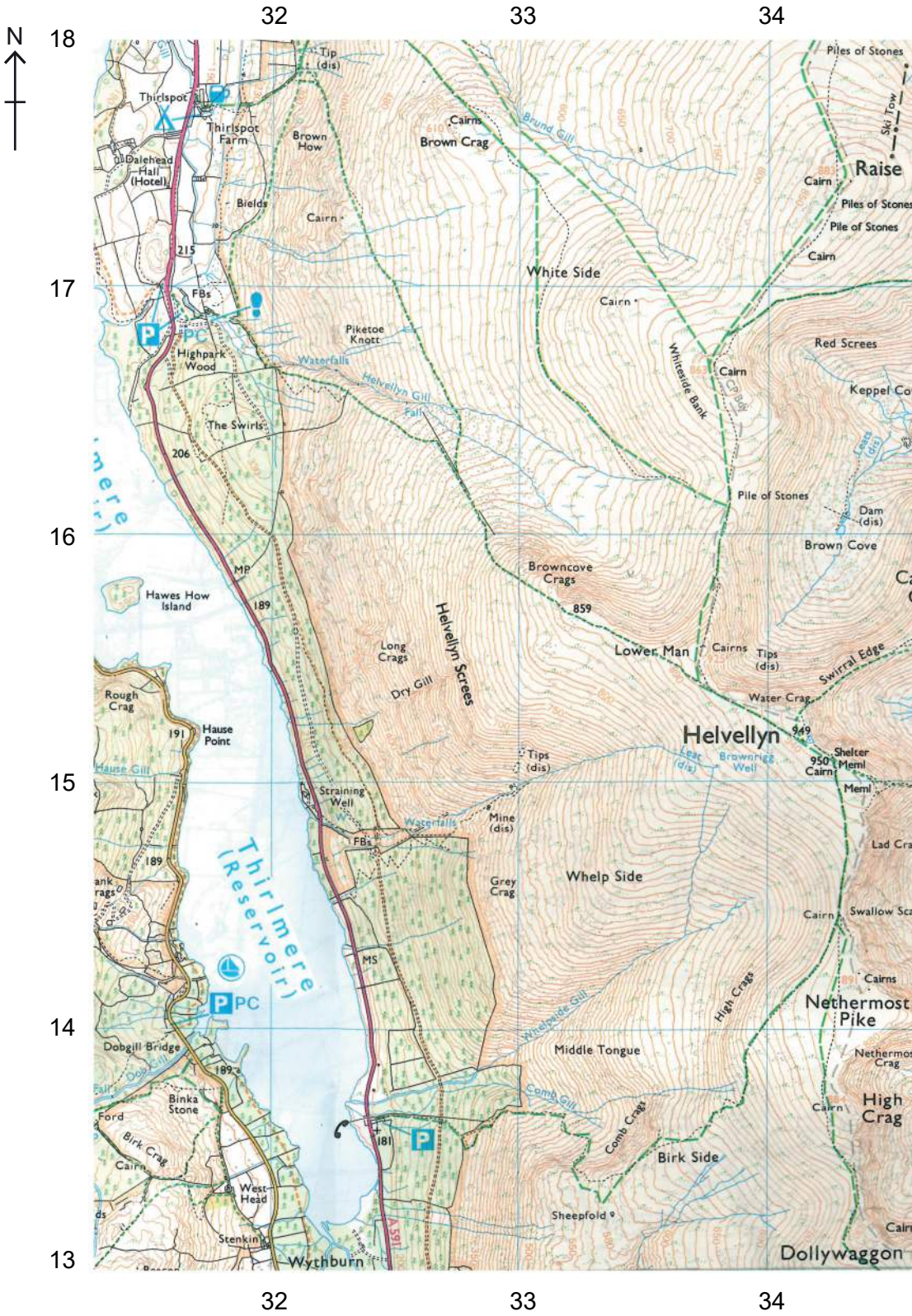

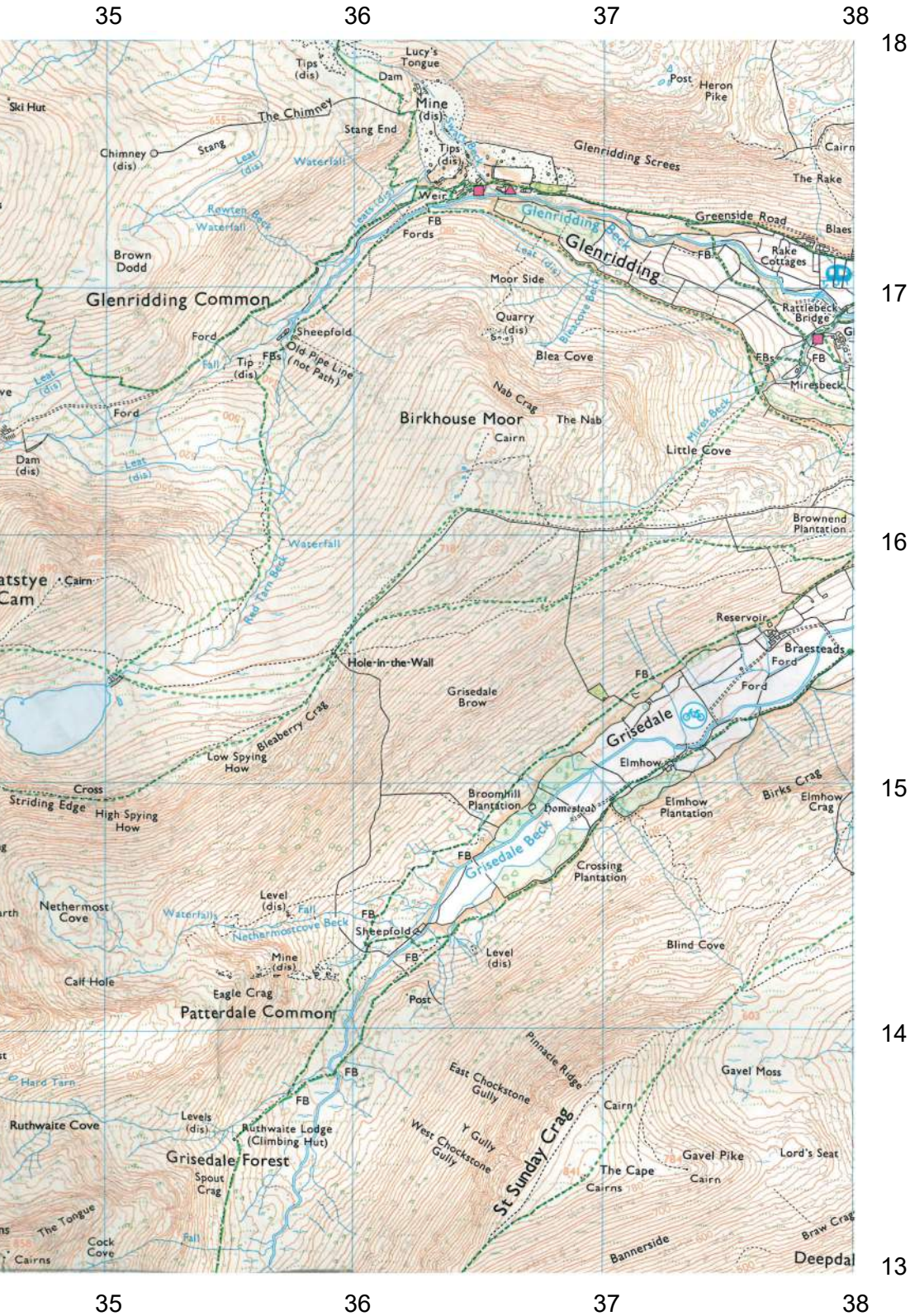

The map extract shows a glaciated area of part of the Lake District in the north-west of England. The scale

Scale:

0 250 500 750 1000

metres

[Source: © Crown copyright 2018

https://xtremepape.rs/

of the map is 1:25 000. The contour interval is 10 metres. The key for the map extract is on page 6.

3. Ordnance Survey 100041139.]

https://xtremepape.rs/

Key:

ROADS AND PATHS

A35 Dual carriageway
A30 Main road
B3074 Secondary road
Road generally more than 4 m wide
Road generally less than 4 m wide
Other road, drive or track, fenced and unfenced
Path
Footpath
Bridleway
Triangulation pillar

VEGETATION Limits of vegetation are defined by positioning of symbols

Coniferous trees
Non-coniferous trees
Coppice
Scrub
Bracken, heath or rough grassland
Marsh, reeds or saltings
Orchard

GENERAL FEATURES

Gravel pit
Sand pit
Other pit or quarry
Landfill site or slag/spoil heap
Youth hostel
Bunkhouse/camping barn/other hostel
pylon pole Electricity transmission line
Slopes
W; Spr Well; spring
National park boundary

HEIGHTS AND NATURAL FEATURES

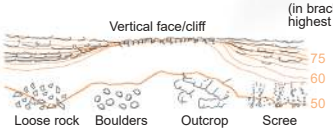

52 Ground survey height
284 Air survey height

Surface heights are to the nearest metre above mean sea level. Where two heights are shown, the first is the height of the natural ground in the location of the triangulation pillar, and the second (in brackets) to a seperate point which is the highest natural summit.

Contours may be at 5 or 10 metres vertical interval

Water
Mud
Sand; sand and shingle

P P&R Parking / park & ride, all year/seasonal
Information centre, all year/seasonal
PC Public convenience
Telephone, public/roadside assistance/emergency
Campsite/caravan site
Public house/s
Walks/trails
Mountain bike trail
Viewpoint
Picnic site
Boat hire

https://xtremepape.rs/

Option G — Urban environments

14. The map shows temperatures for Dublin, Ireland, at 22:00 during a winter evening.

Removed for copyright reasons

https://xtremepape.rs/